Econ 337 Spring 2014
Homework #1 Due 2/13/14
70 points

For the following questions use the attached futures and options data. Assume historical expected basis of -$0.30 per bushel and a commission of $0.01 per bushel for both crops. **Show the math and draw the graph.**

1.

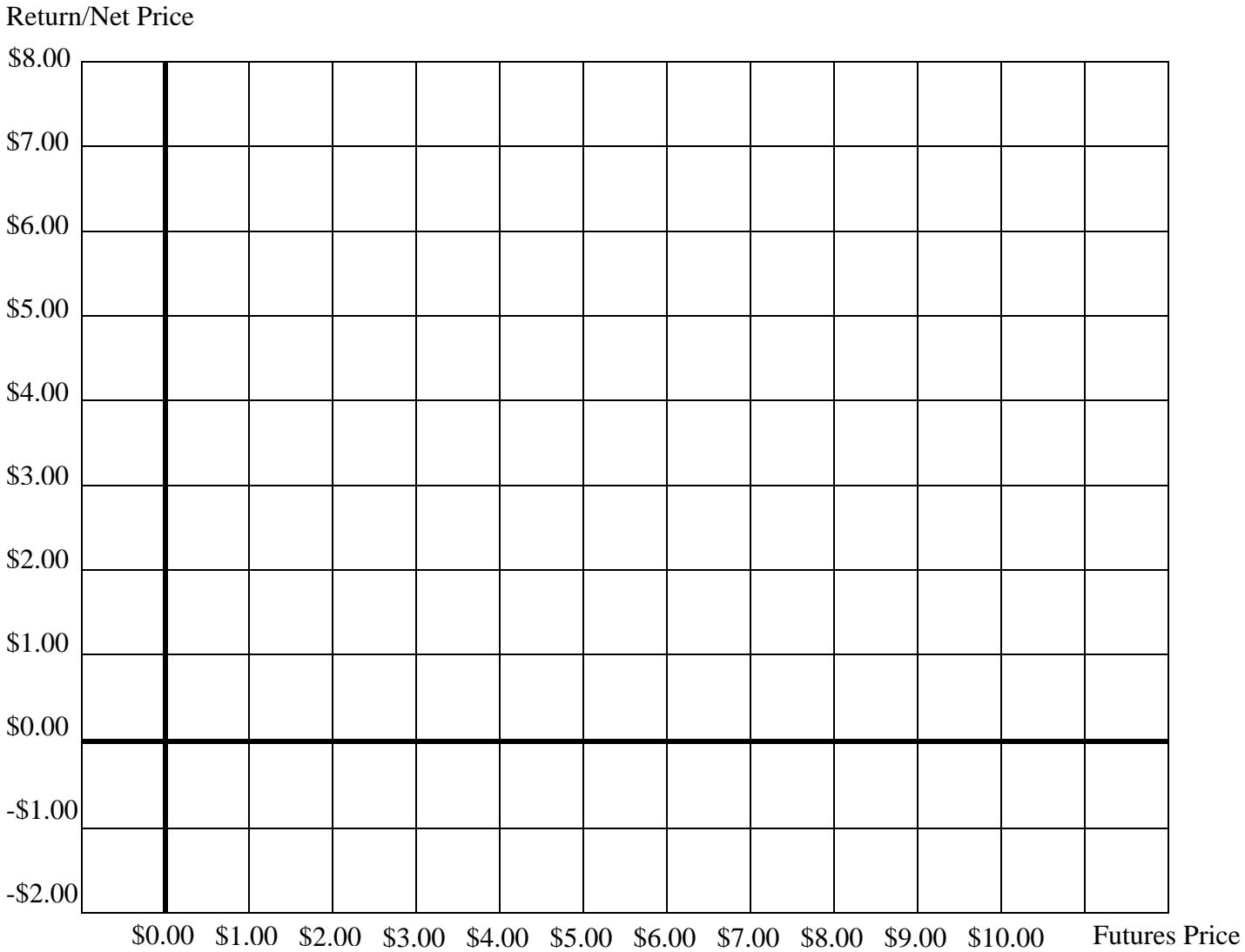

A speculator buys a $4.00 put option on Dec. 2014 corn futures. What does she pay for the option? At what price does she breakeven (where her return is equal to zero)? If the Dec. 2014 corn futures price falls to $3, what is her return?

2.

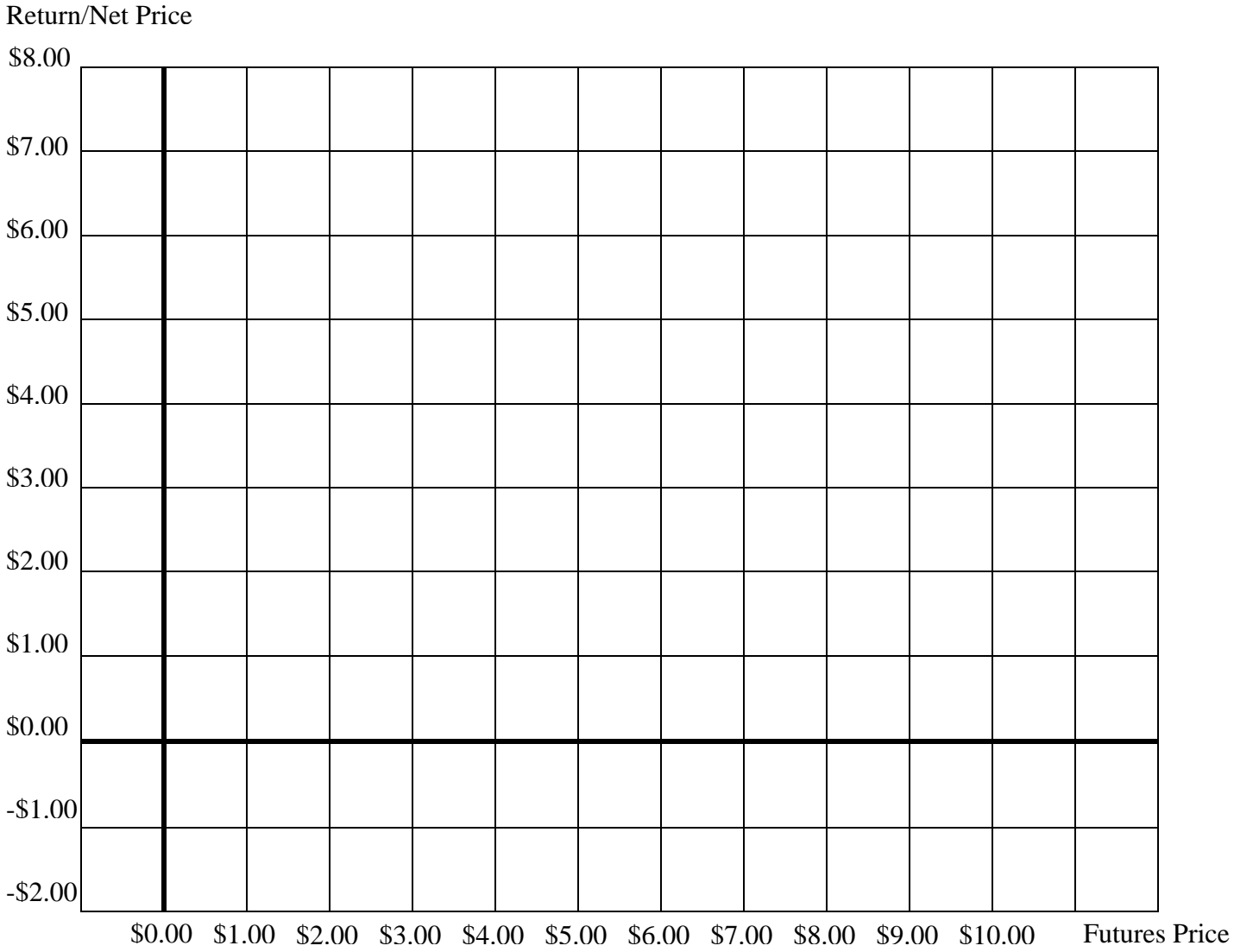

A hedger (producer) buys a $4.00 put option on Dec. 2014 corn futures. What is her floor price with the option in place? If the Dec. 2014 corn futures price falls to $3, what is her net price?

3.

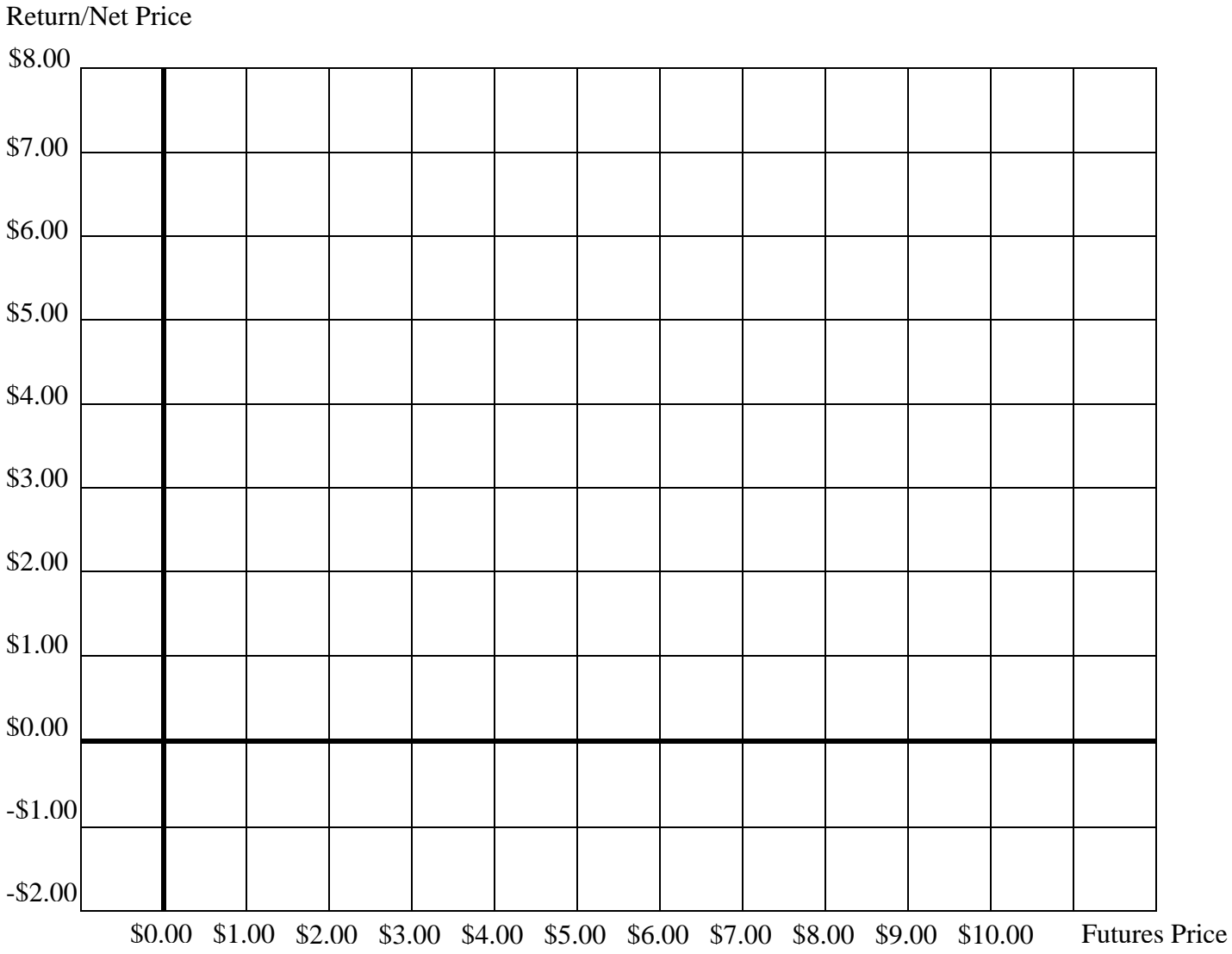

Instead of buying that $4.00 put option, the producer does a short hedge. What is her floor price with the short hedge in place? If the Dec. 2014 corn futures price falls to $3, what is her net price?

4.

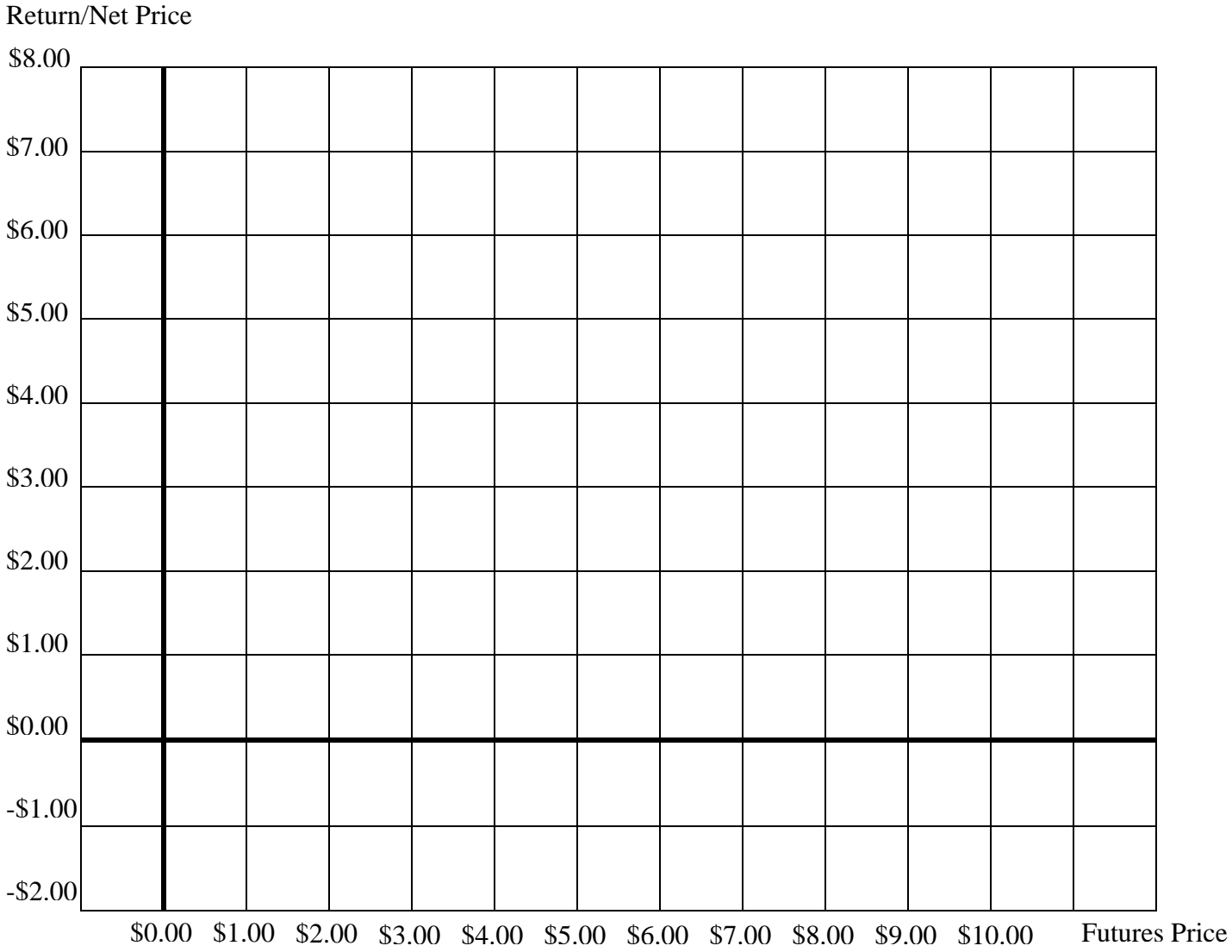

If the speculator in question 1 also sold a $5.00 call option on Dec. 2014 corn futures, does that change her breakeven price? If so, what is the new breakeven price?

5.

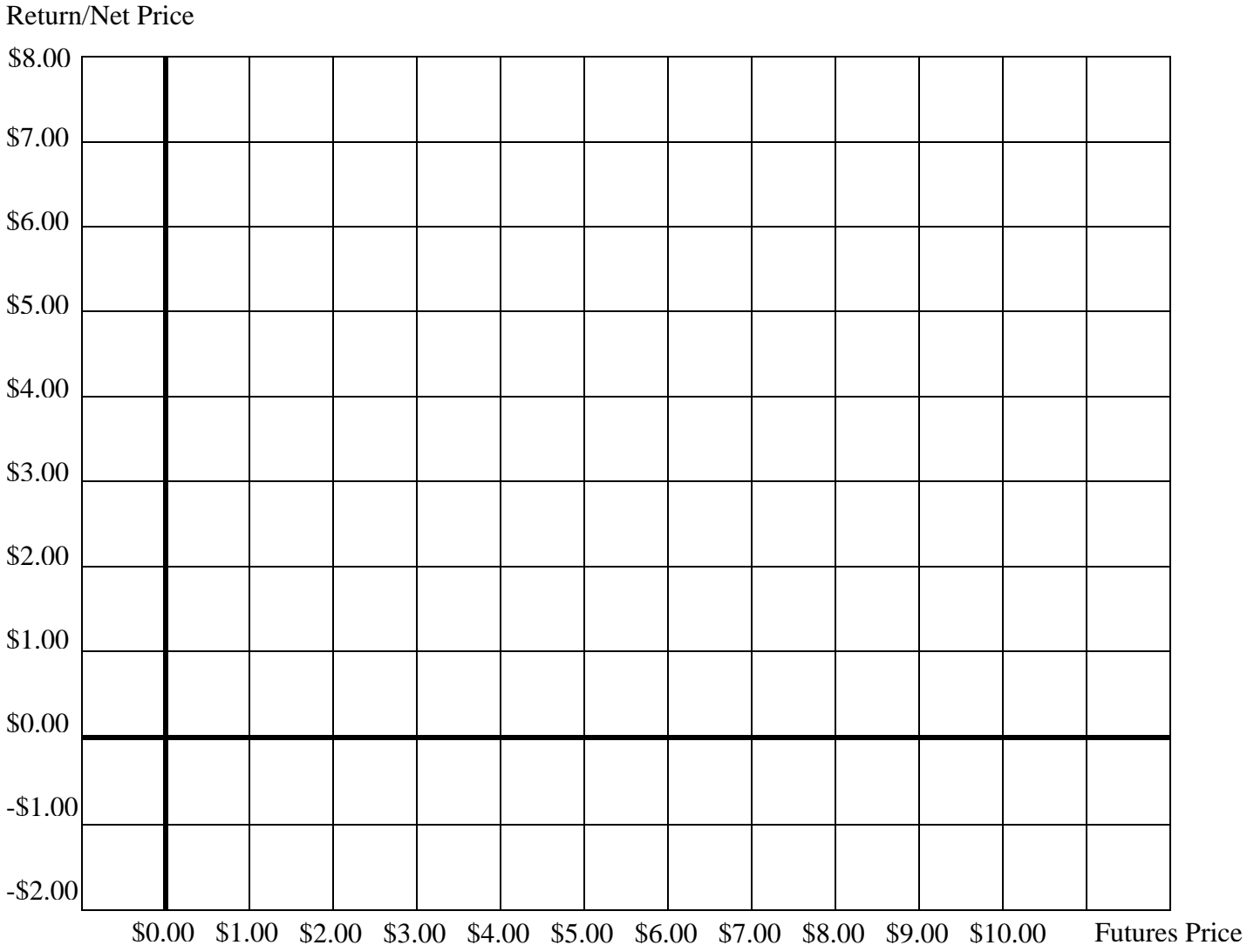

If the hedger in question 2 also sold a $5.00 call option on Dec. 2014 corn futures, does that change her floor price? If so, what is the new floor price?

6.

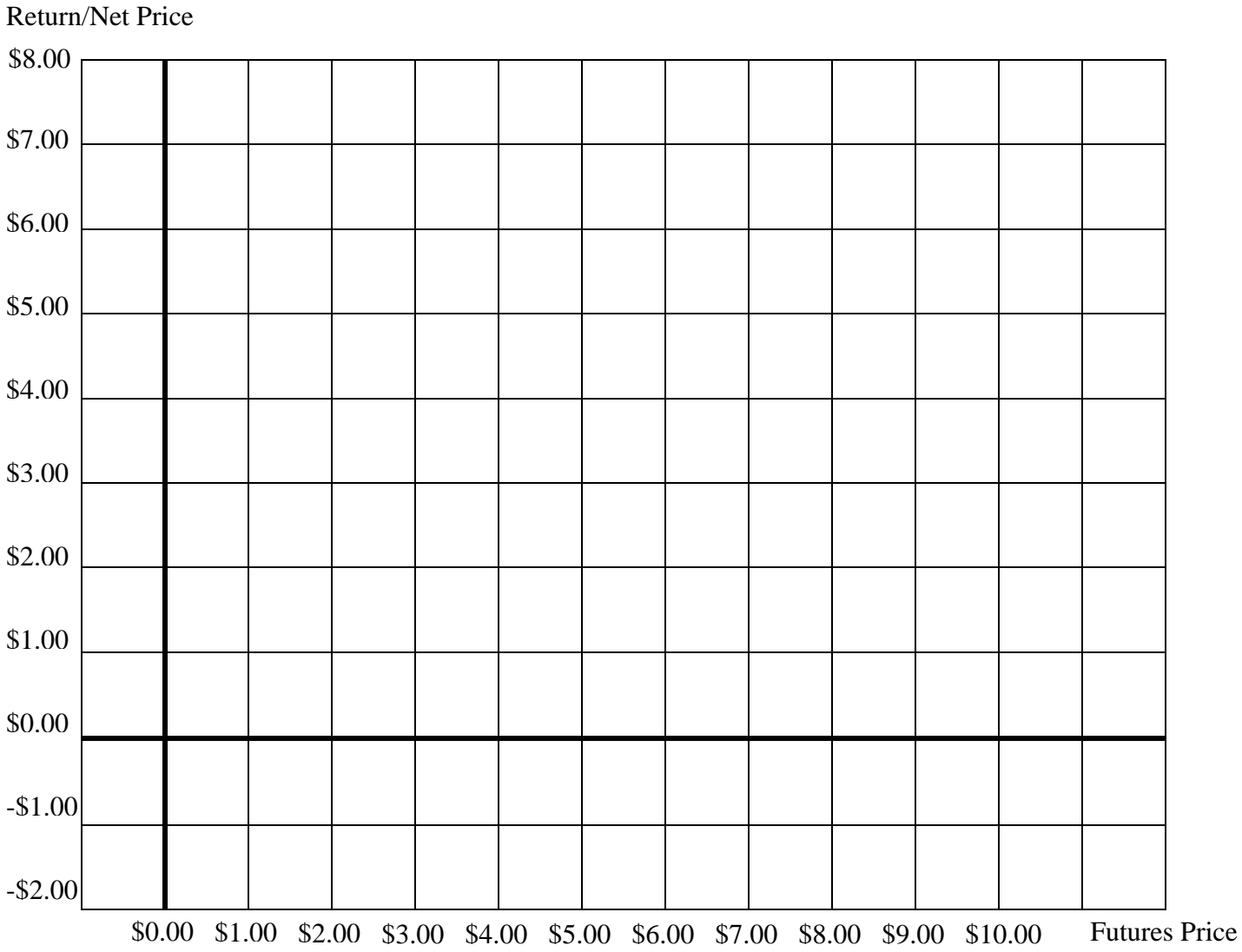

A speculator buys a $5.00 call option on Dec. 2014 corn futures. What does she pay for the option? At what price does she breakeven? If the Dec. 2014 corn futures price falls to $4, what is her return? If the Dec. 2014 corn futures price rises to $6, what is her return?

7.

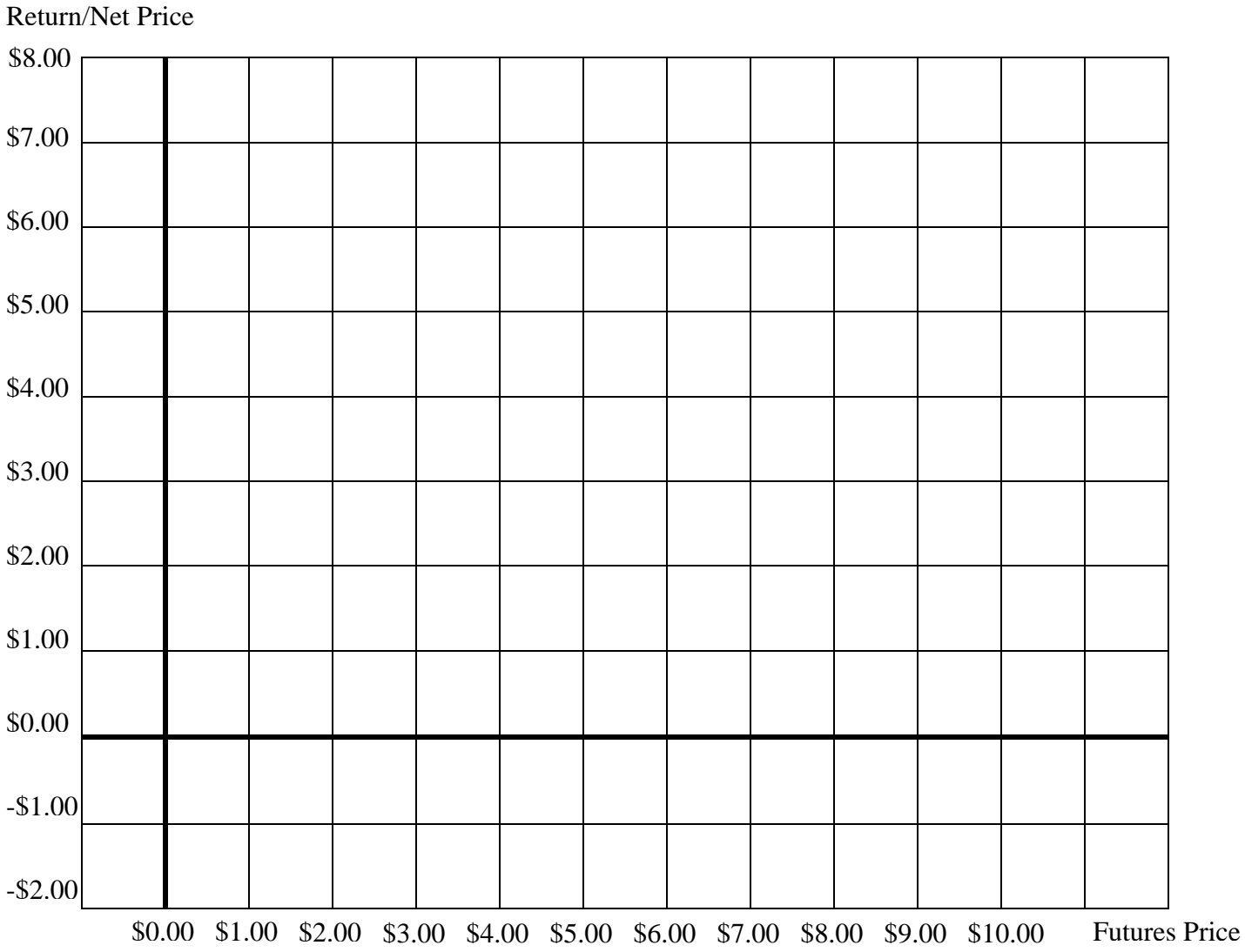

A hedger (processor) buys a $5.00 call option on Dec. 2014 corn futures. What is her ceiling price with the option in place? If the Dec. 2014 corn futures price falls to $4, what is her net price?

All prices and premiums are listed in dollars per bushel

Dec. 2014 Corn
Futures Price 4.60

Options	Strike Price	Premium	Options	Strike Price	Premium
Put	3.50	0.03	Call	3.50	1.12
Put	3.60	0.04	Call	3.60	1.03
Put	3.70	0.05	Call	3.70	0.95
Put	3.80	0.07	Call	3.80	0.87
Put	3.90	0.09	Call	3.90	0.79
Put	4.00	0.12	Call	4.00	0.71
Put	4.10	0.15	Call	4.10	0.64
Put	4.20	0.18	Call	4.20	0.58
Put	4.30	0.22	Call	4.30	0.51
Put	4.40	0.26	Call	4.40	0.46
Put	4.50	0.31	Call	4.50	0.41
Put	4.60	0.36	Call	4.60	0.36
Put	4.70	0.42	Call	4.70	0.32
Put	4.80	0.48	Call	4.80	0.28
Put	4.90	0.54	Call	4.90	0.25
Put	5.00	0.61	Call	5.00	0.21
Put	5.10	0.68	Call	5.10	0.19
Put	5.20	0.76	Call	5.20	0.16
Put	5.30	0.84	Call	5.30	0.14
Put	5.40	0.92	Call	5.40	0.12
Put	5.50	1.00	Call	5.50	0.11